# Multiplication sentences from pictures

**1** Complete the sentences to match the picture.

**a)**

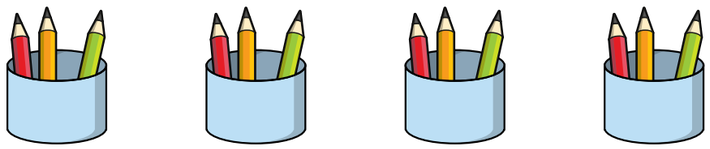

4 lots of 3 = 12

4 multiplied by 3 = 12

4 × 3 = 12

**b)**

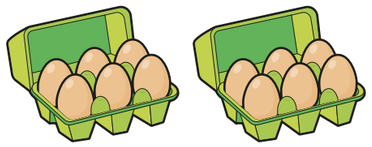

2 lots of 6 = 12

2 multiplied by 6 = 12

2 × 6 = 12

**c)**

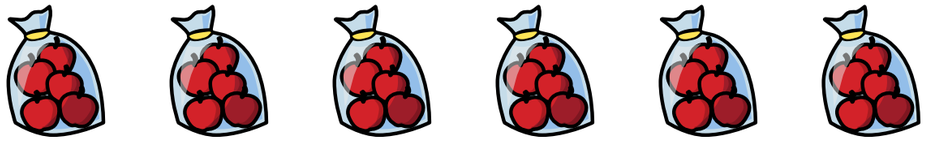

6 lots of 5 = 30

6 multiplied by 5 = 30

6 × 5 = 30

**d)**

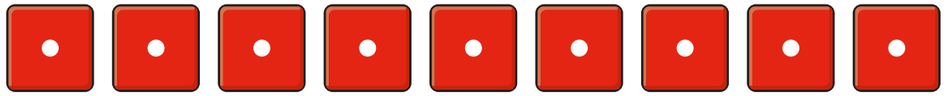

9 lots of 1 = 9

9 multiplied by 1 = 9

9 × 1 = 9

© White Rose Maths 2019

**2** Draw a picture for each sentence.

**a)**

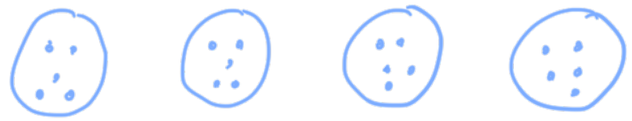

4 lots of 5

Various answers.

**b)** 2 multiplied by 4

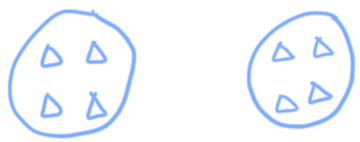

**c)** 3 × 5

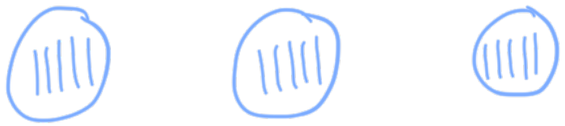

**3** Complete the sentences for each picture.

**a)**

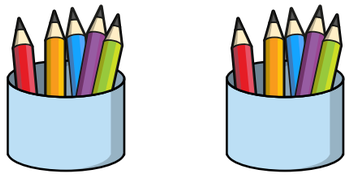

| 2 | lots of | 5 | = | 10 |
|---|---|---|---|---|

| 2 | × | 5 | = | 10 |
|---|---|---|---|---|

**b)**

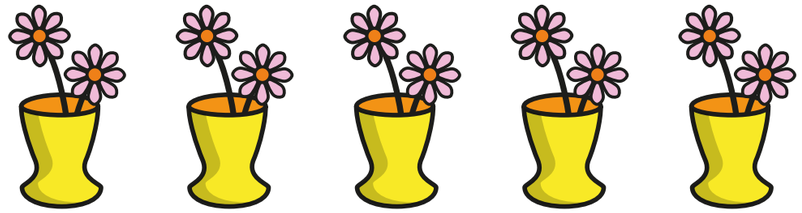

| 5 | lots of | 2 | = | 10 |
|---|---|---|---|---|

| 5 | × | 2 | = | 10 |
|---|---|---|---|---|

What is the same about the number sentences?

What is different?

**4** **a)** The answer is 12

What could the multiplication be?

Various answers.

Compare answers with a partner.

**b)** Now the answer is 15

What could the multiplication be?

Various answers.

Can you write more or fewer multiplications for 15?

© White Rose Maths 2019